

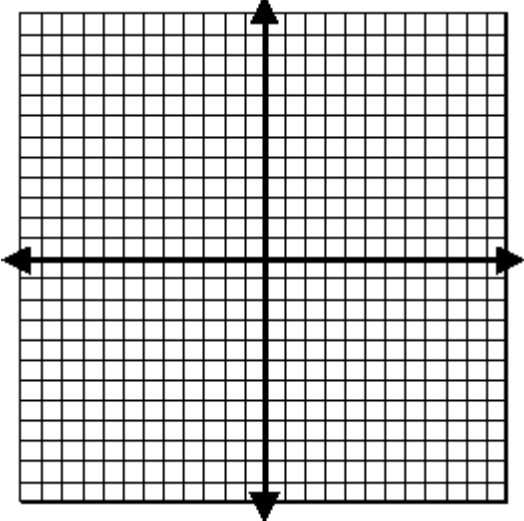
Algebra 1
Section 5.7 p278

Name _____

3.	4.	5.	6.
----	----	----	----

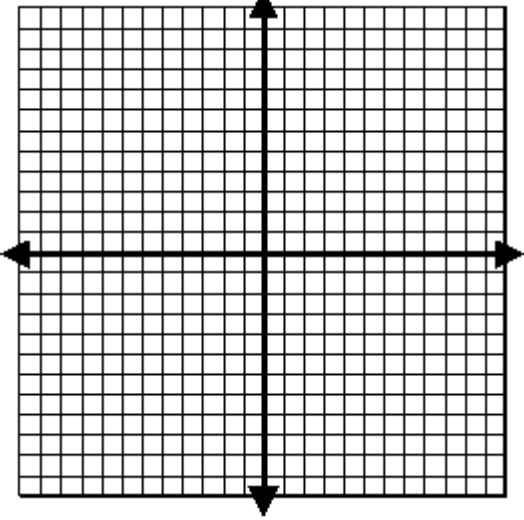
8.	10.
----	-----

12.



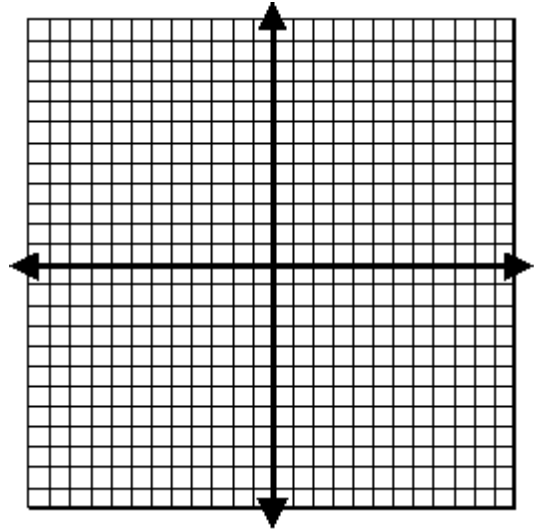
A coordinate plane grid with x and y axes. The grid is 20 units wide and 20 units high. The x-axis and y-axis are represented by lines with arrows at both ends, intersecting at the center of the grid.

14.

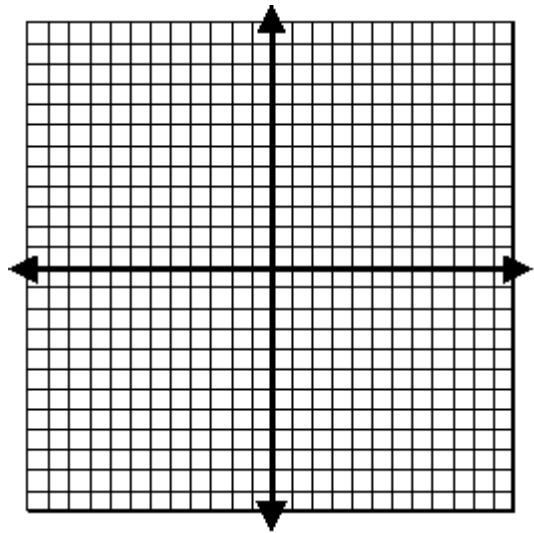


A coordinate plane grid with x and y axes. The grid is 20 units wide and 20 units high. The x-axis and y-axis are represented by lines with arrows at both ends, intersecting at the center of the grid.

16.



18.



In 27 and 28, describe the error. Do not correct.

27.

28.

In 29 - 31, write a system of linear inequalities that represents the situation. Do not graph.

29.

30.

31.